Stage 1

Notes and rests

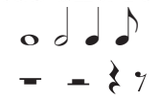

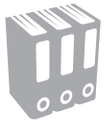

Facts box

NAME	COUNTS	NOTES	RESTS
Semibreve (whole note)	4	𝅝	𝄻
Minim (half note)	2	𝅗𝅥	𝄼
Crotchet (quarter note)	1	♩	𝄽
Quaver (eighth note)	½*	♪	𝄾

* Two quavers ♫ fit into one ♩ count.

1 Write the correct name under each note.

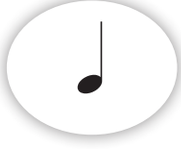

_____

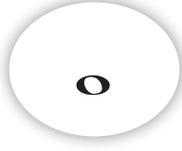

_____

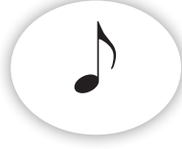

_____

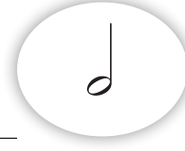

_____

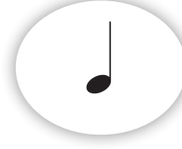

_____

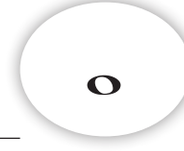

_____

2 Draw the correct note over each name.

Minim

Quaver

Semibreve

Crotchet

Whole note

3 Draw the correct rest over each name.

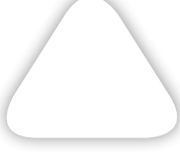

Crotchet

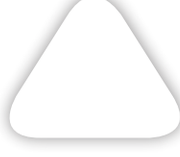

Quaver

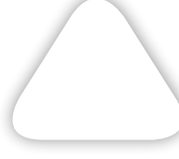

Minim

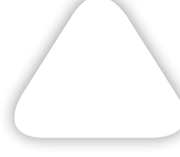

Semibreve

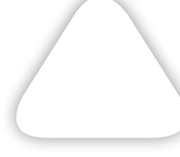

Eighth note

4 Write the total number of counts under each of these.

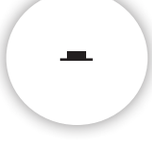

_____

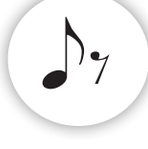

_____

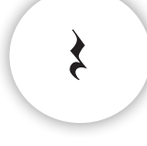

_____

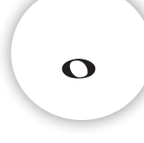

_____

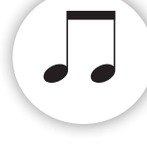

_____

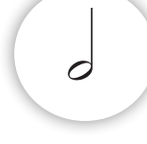

_____

Stage 7

C major scale
Degrees of the scale
Tones and semitones

Facts box

We often use words to help us measure things. We might use the words 'small', 'medium', and 'large' to measure our favourite drink. To measure the distance between sounds (or pitch), we use **tone** and **semitone**. The smallest distance is a semitone; two semitones make a tone. The word 'semi' means 'half' – like a semi-detached house or a semicircle.

- All major scales are made up of the same pattern of tones and semitones. Here are the note names and measurements of the C major scale:

C		D		E		F		G		A		B		C
	tone		tone		semitone		tone		tone		tone		semitone	

- Every note in the scale is given a **degree**, from 1 (the lowest note) up to 8 (the highest note). For example, in C major, G is the fifth degree.

1

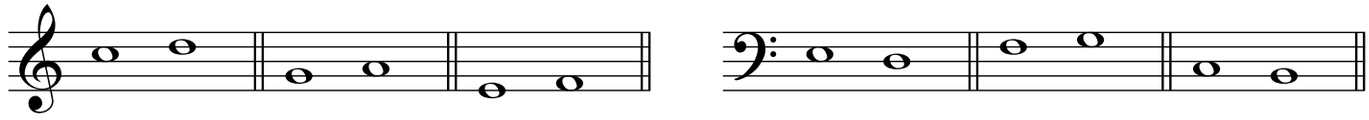

Label these examples as either a tone or a semitone.

_____ _____ _____ _____ _____ _____

2

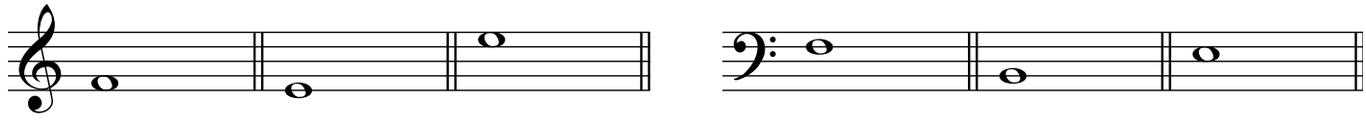

Add the second note in each of these examples to create a tone or semitone.

tone semitone tone semitone semitone tone

3

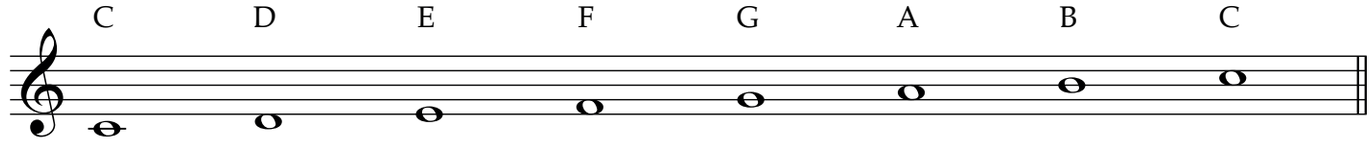

Number the degrees of the C major scale. The first one has been filled in for you.

Degree: 1 _ _ _ _ _ _ _

4 Now mark the semitones of the scale above using a bracket (⌐).

Theory box of fun

The word 'scale' comes from the Latin word scala, meaning a ladder or a flight of stairs. How does a scale resemble a ladder or stairs?

8

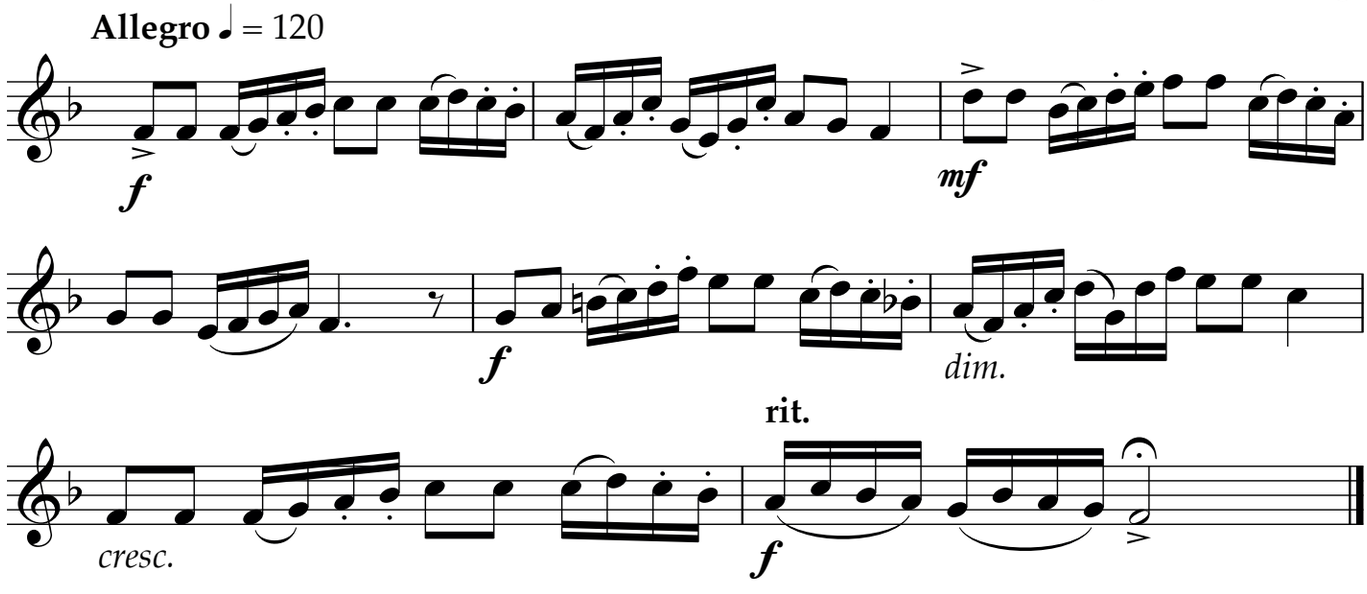

Have a look at this piece and then answer the quiz questions.

Take them sheep off my field

Traditional North West Buckinghamshire folk song

Explain the following terms and signs:

- Allegro _____
- ♩ = 120 _____
- *f* _____ *mf* _____
- *dim.* _____ *cresc.* _____
- > _____
- Dots over and under notes _____

Add the missing words in these sentences:

- The time signature is _____. It means _____ in a bar.
  Now insert the time signature at the correct place.
- The music begins in the key of _____.
- The music is written in the _____ clef.
- The tune in bar 1 reappears in bar _____.
- Give the letter names of the lowest _____ and highest _____ notes in the piece.
- Name a note that occurs but doesn't belong to the key of the music _____.

Circle one example of each of the following where they appear in the music:

- A semitone
- An ascending 6th
- An ascending 3rd
- A tone
- A descending 5th
- A descending 2nd
- A descending 4th

Circle the instruments you think would give an effective performance of this tune:

Violin **Organ** **Tuba** **Recorder** **Triangle** **Clarinet** **Serpent**